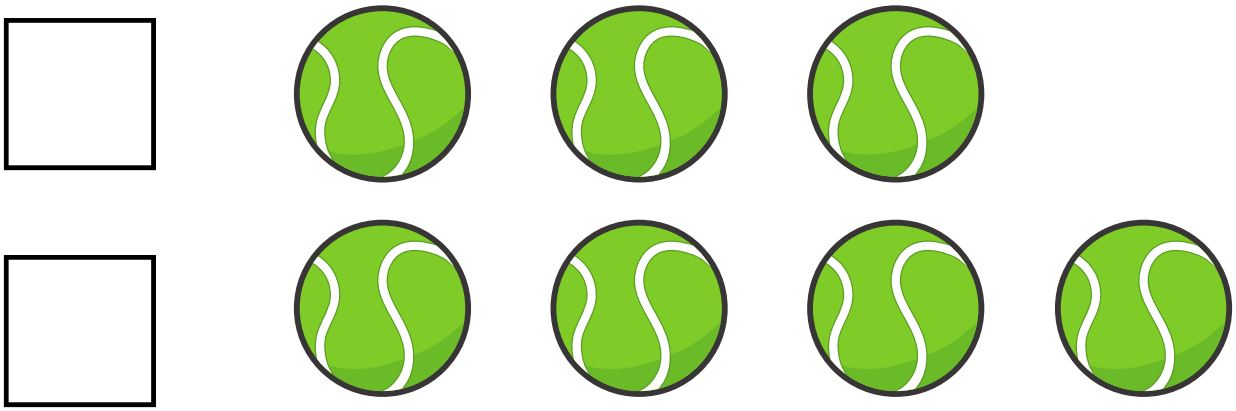

Which one shows 3 balls?
Make an X in the box.

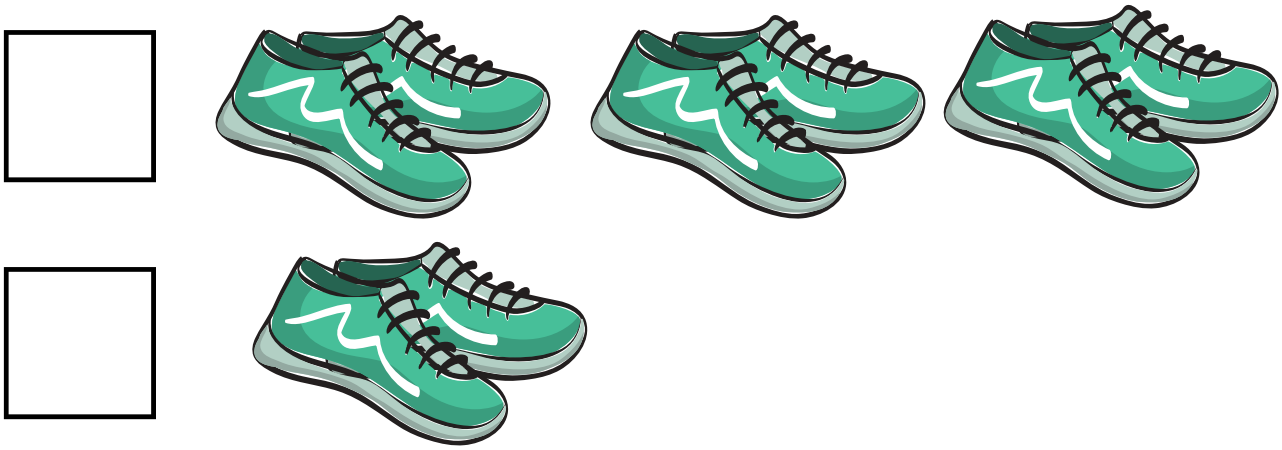

Which one shows 2 shoes?
Make an X in the box.

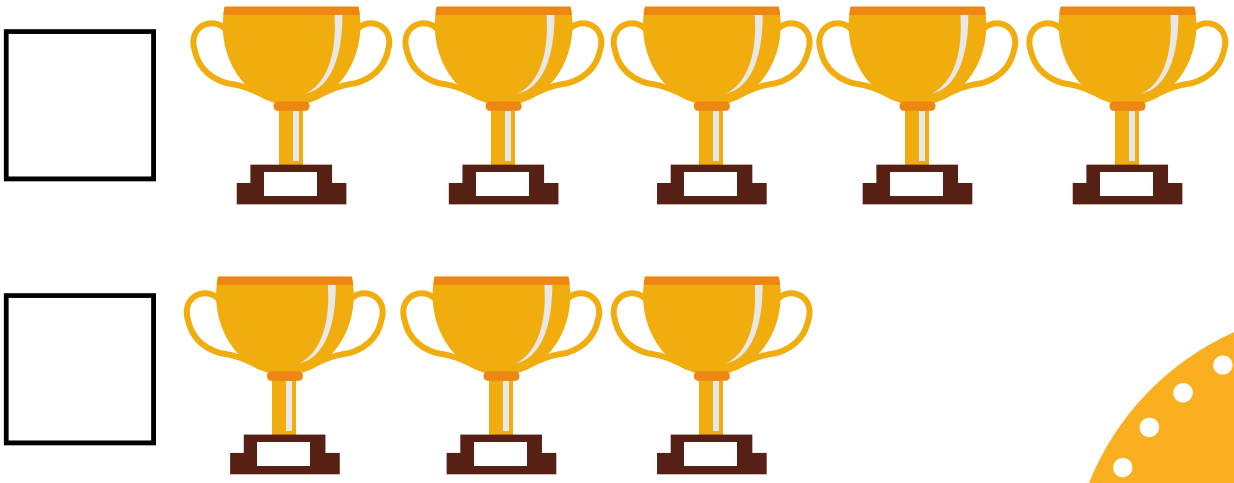

Which one shows 5?
Make an X in the box.

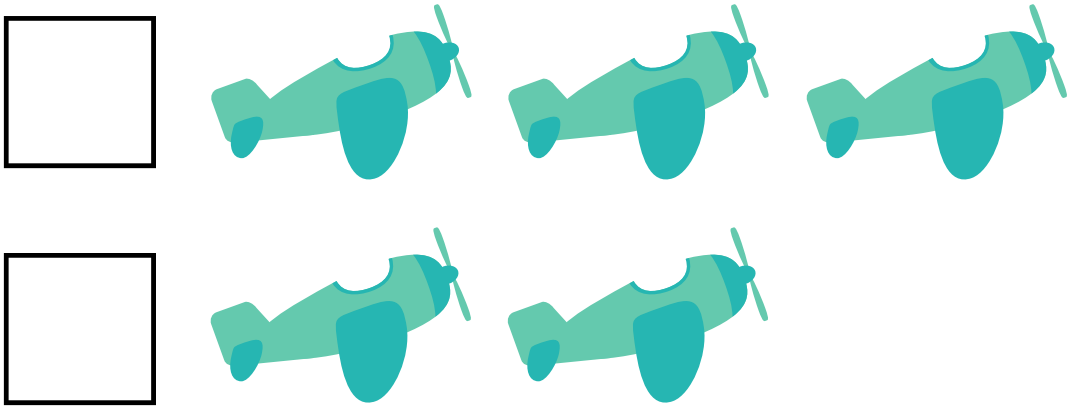

Which one has 1 more?
Make an X in the box.

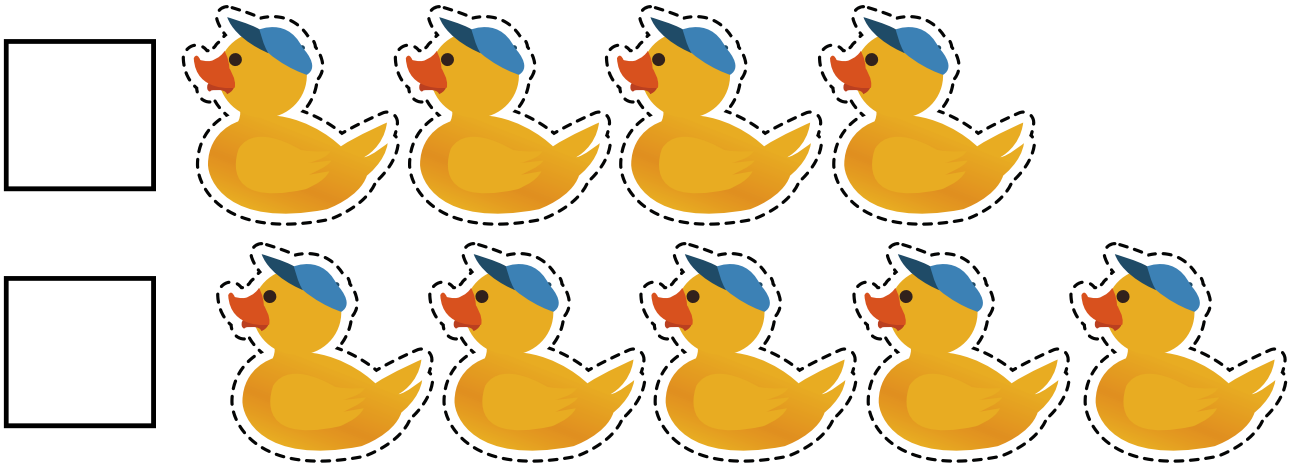

Which one has 1 more?
Make an X in the box.

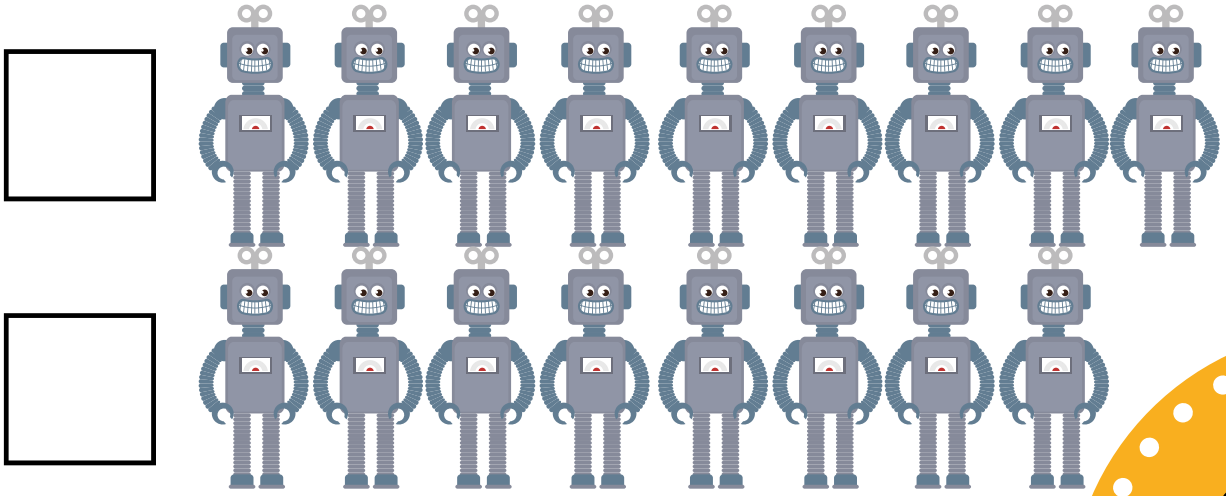

Which one has 1 more?
Make an X in the box.

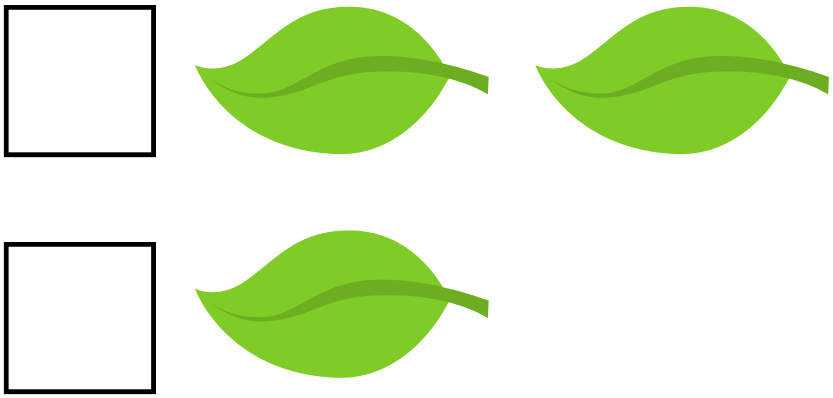

Which one has 1 more?
Make an X in the box.

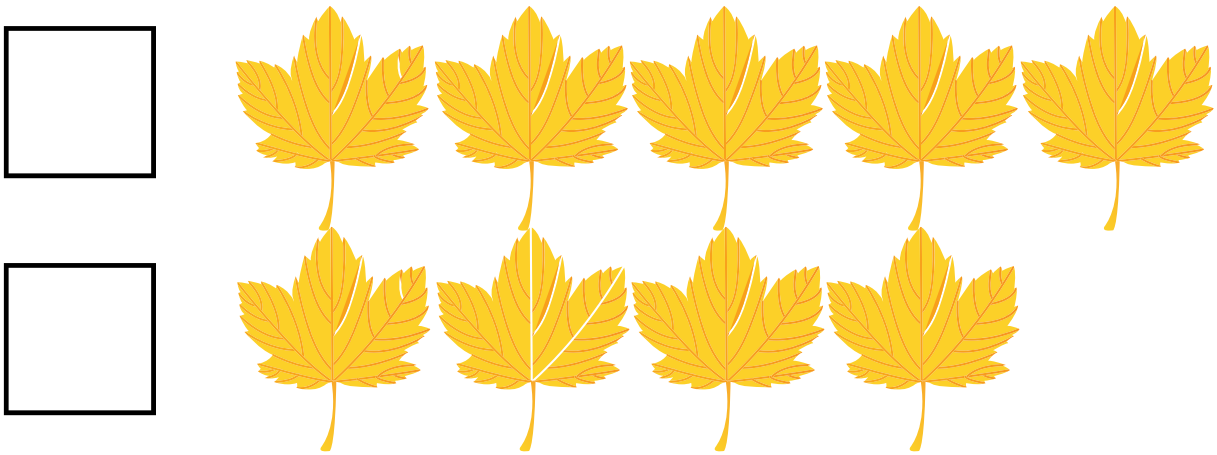

Which one has 1 more?
Make an X in the box.

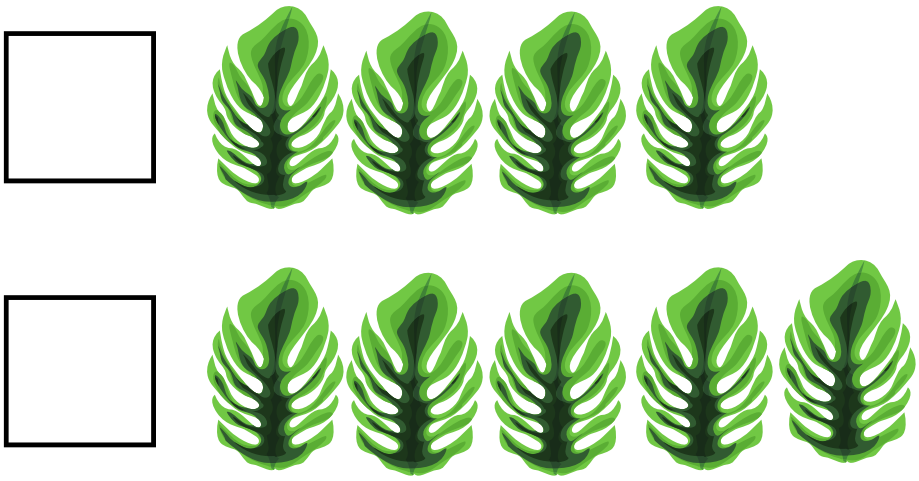

Which one has 1 more?
Make an X in the box.

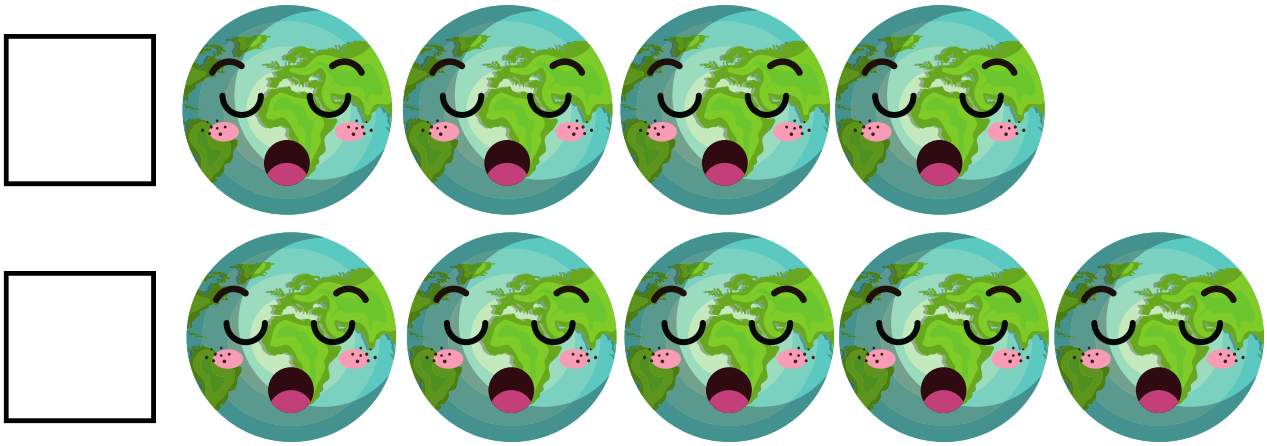

Which one has 1 less?
Make an X in the box.

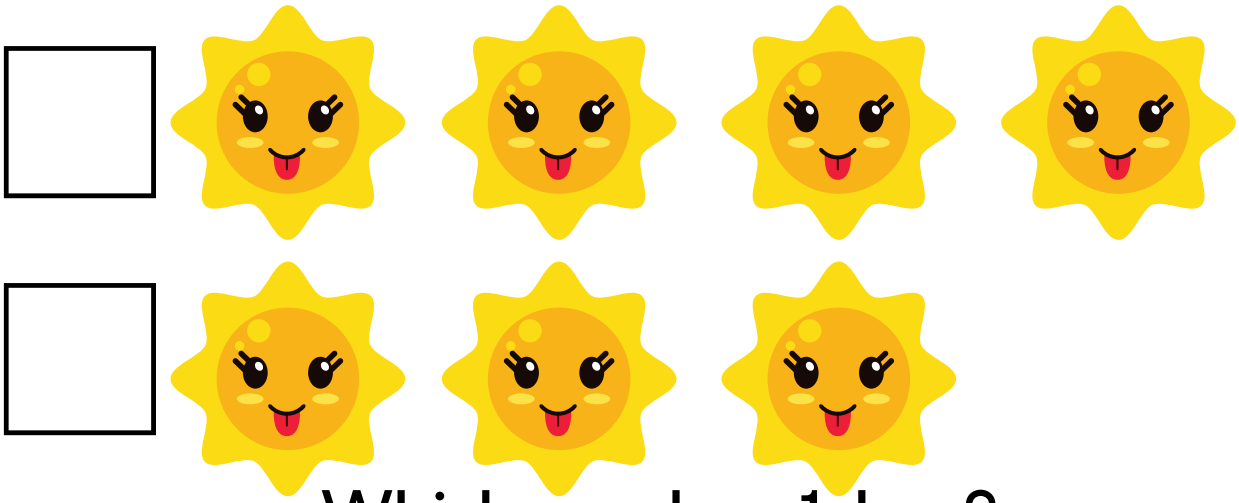

Which one has 1 less?
Make an X in the box.

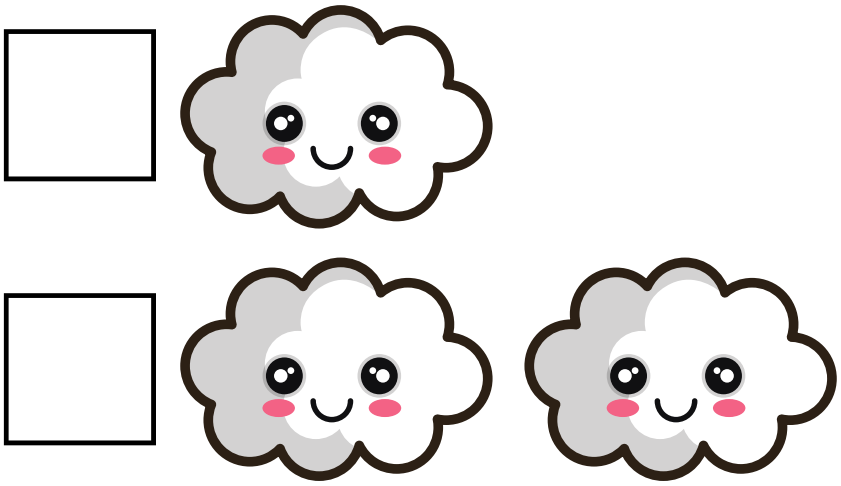

Which one has 1 less?
Make an X in the box.

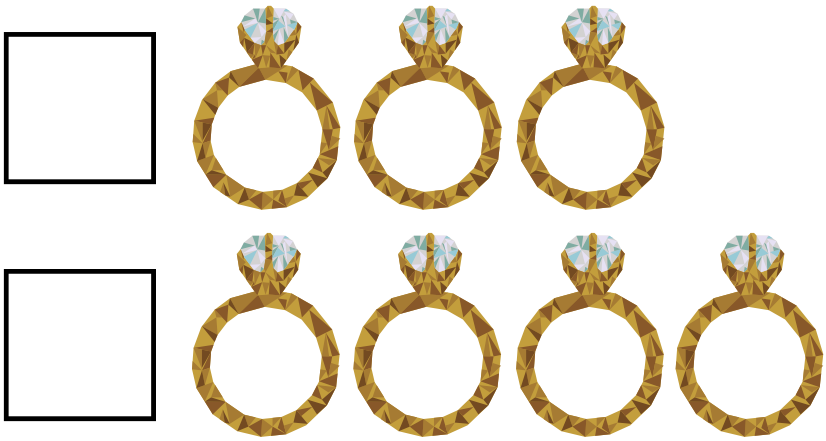

Which one has 1 less?
Make an X in the box.

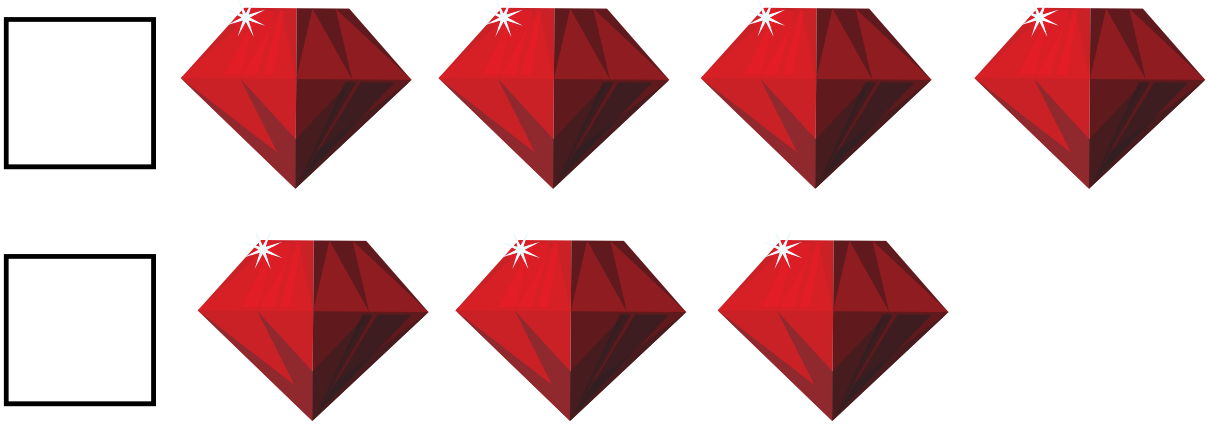

Which one has 1 less?
Make an X in the box.

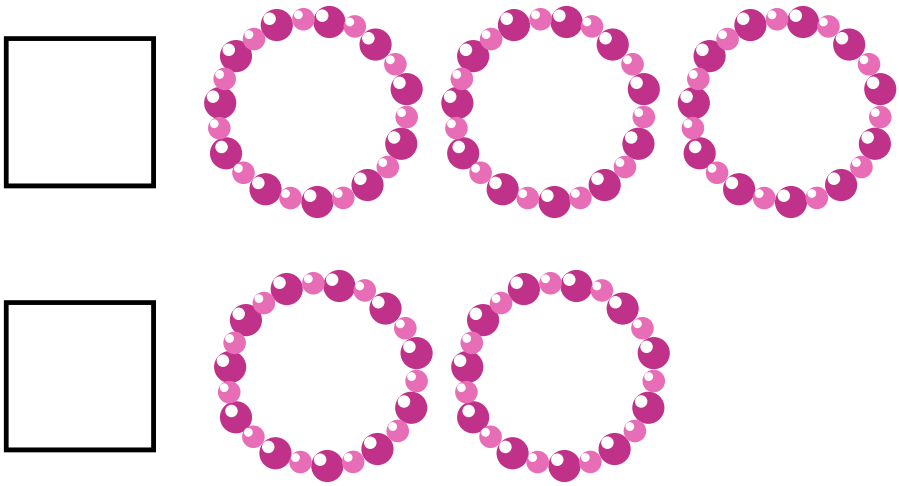

Which one has 1 less?
Make an X in the box.